De los 49 balones que hay en la bodega 2/7 de Futbol.

¿cuántos balones son de Futbol?

49

2
—
7

son de Futbol

49 | 7
7

$7 \times 2 = \boxed{14}$

tarea

Realizar las pag 54 y 55 del modulo

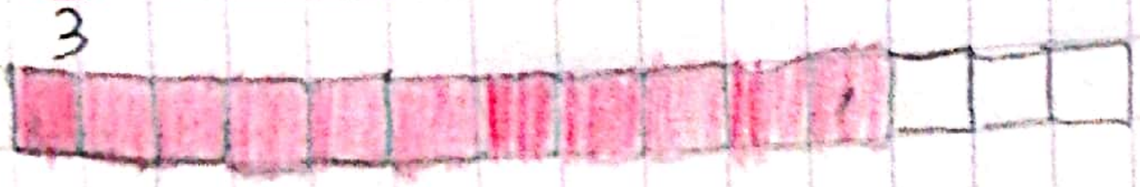

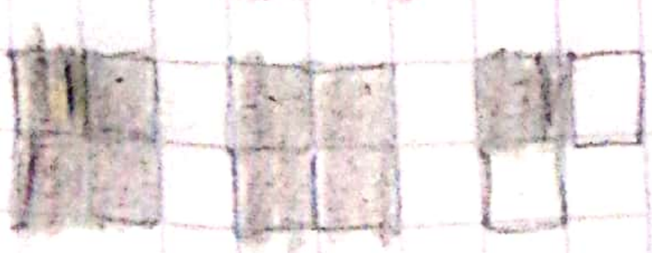

$\frac{11}{3}$

$\frac{9}{2}$

$\frac{7}{3}$

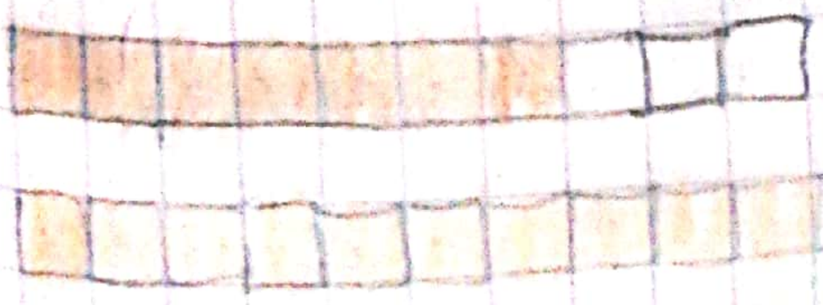

$\frac{10}{4}$

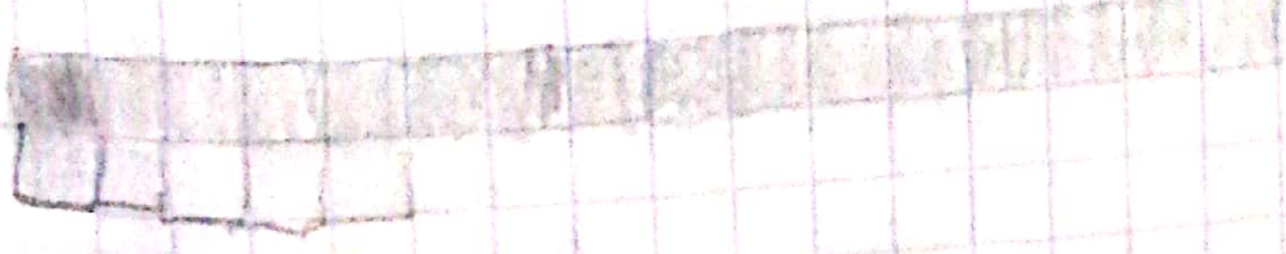

$\frac{12}{5}$

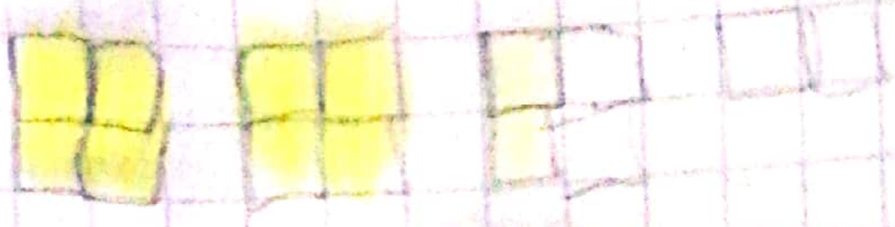

$\frac{8}{6}$