Actividad

Escribe el valor de las siguientes figuras

♩. = uno y medio

♩♩♩♩. = 2'5

♩♩♩. = 1'5

♩♩♩. = 2'5

𝅝. = 6

♩♩.♩. = 5'5

♩𝅗𝅥. = 5

♩. = 3

♩𝅝. = 8